Turn On to Geometry (5 - 6)

Name _____

Read each problem carefully. Answer as many as you can. Write answers clearly. You may write on this test.

1.

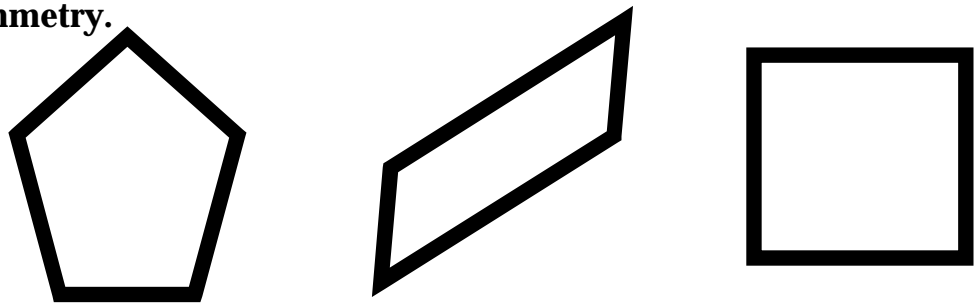

If the polygons below have lines of symmetry, draw <u>all</u> lines of symmetry.

2.

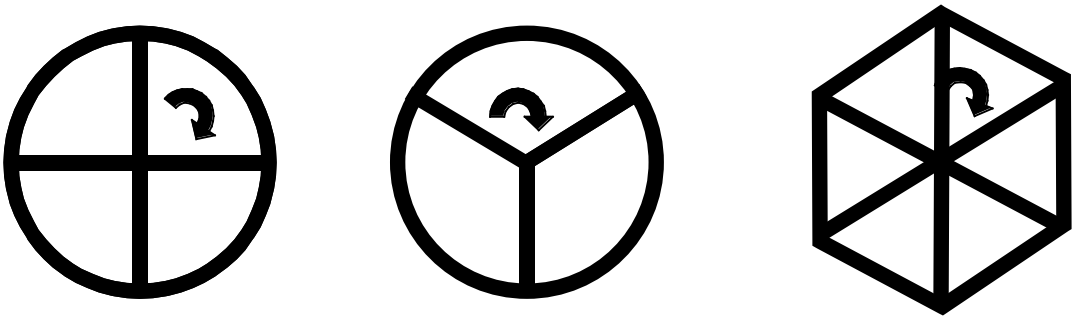

Each figure is divided into equal parts. For the indicated angles, write the number of degrees on the line under each shape.

_____ _____ _____

3.

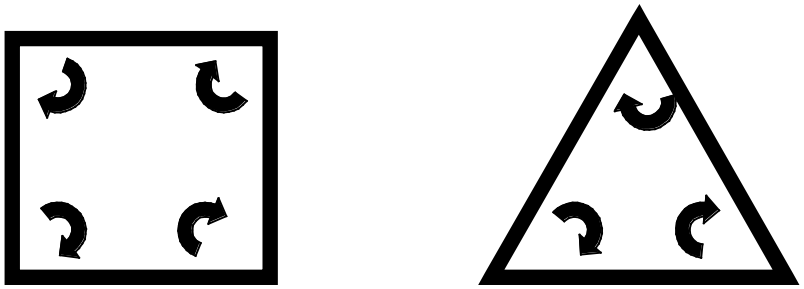

Write the <u>total</u> number of degrees for the vertex angles for each shape.

_____ _____

TEAMS Mathematics © 2002 by the Los Angeles County Office of Education

4. Circle all of the polygons that are correctly described by the word in each section.

a.

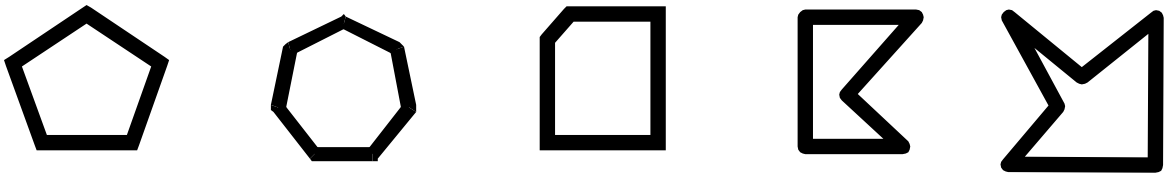

pentagon

b.

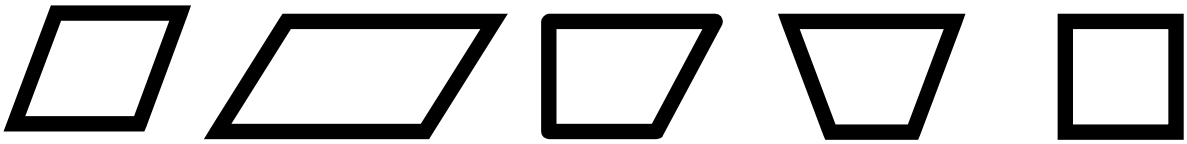

parallelogram

c.

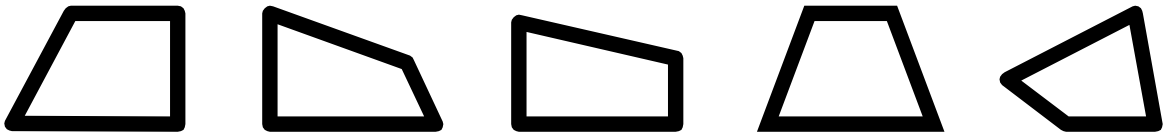

trapezoid

d.

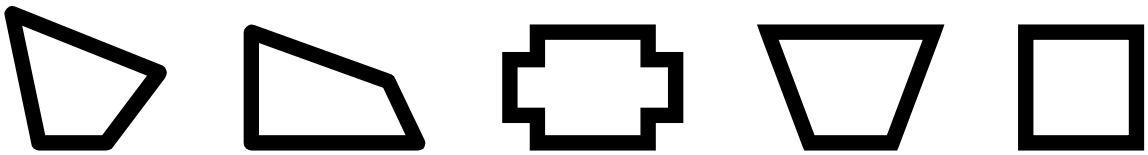

quadrilateral

TEAMS Mathematics © 2002 by the Los Angeles County Office of Education

5.

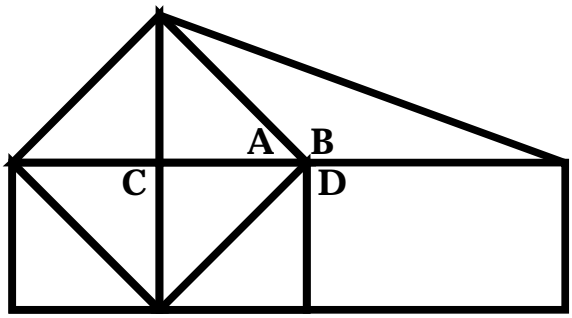

In the design below, estimate the angle measures. Write your estimates on the spaces next to the letters that identify the angles.

A. _____

B. _____

C. _____

D. _____

6.

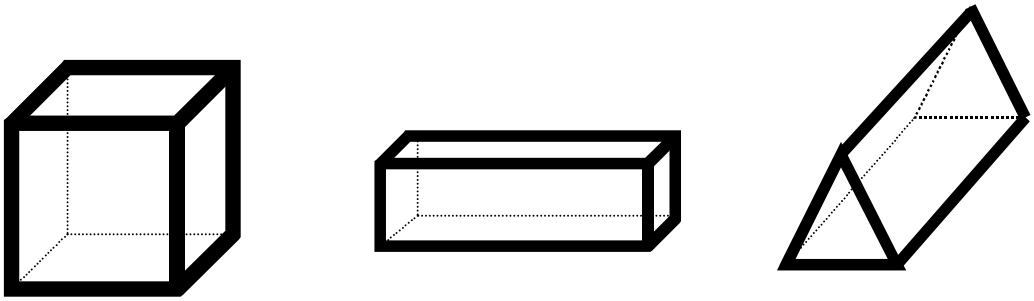

Circle all words that best describe all figures below.

prisms **pyramids** **polygons** **polyhedrons**

7.

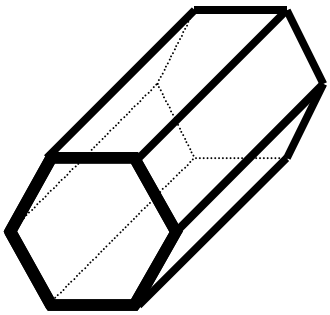

Put numbers beside the terms to indicate how many of each of the polygon shapes are needed to build the three-dimensional figure below.

triangles _____

squares _____

hexagons _____

rectangles _____

octagons _____

TEAMS Mathematics © 2002 by the Los Angeles County Office of Education

8.

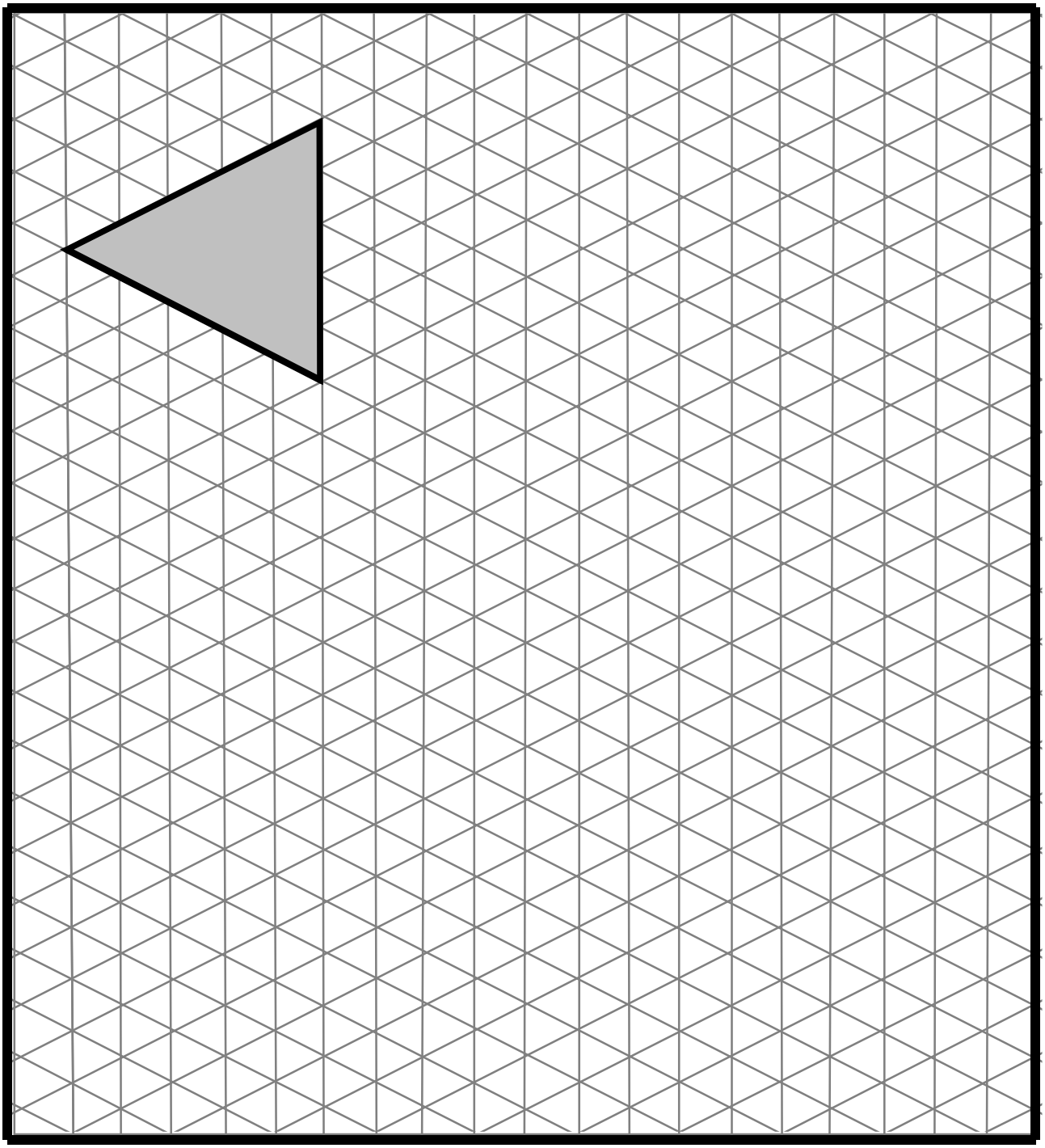

Use the triangle grid paper and make two more triangles, one <u>congruent</u> and one <u>similar</u> to the triangle shaded below. Shade in the figures you drew and label each figure.

TEAMS Mathematics © 2002 by the Los Angeles County Office of Education

9. Here is a top, front, and side view of a three-dimensional figure. Using linking cubes, predict how many cubes it would take to build the figure. Put your answer on the line provided below.

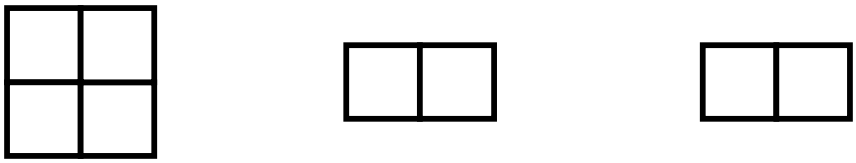

Top **Front** **Side**

Number of cubes: _____

10.

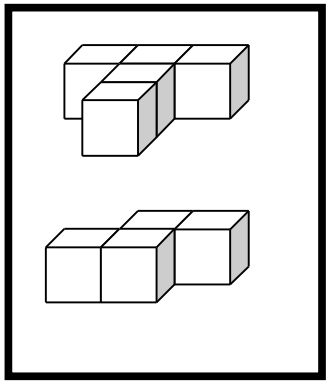

Here are two puzzle pieces. Circle the figures below that can be made from the two pieces shown.

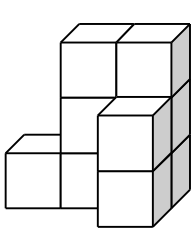

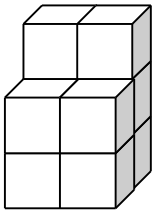

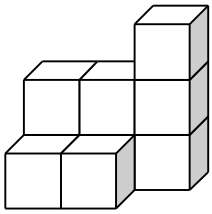

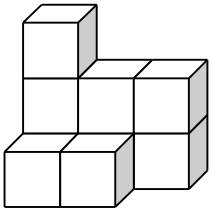

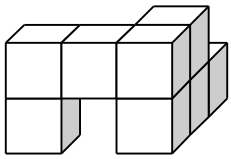

TEAMS Mathematics © 2002 by the Los Angeles County Office of Education

11.

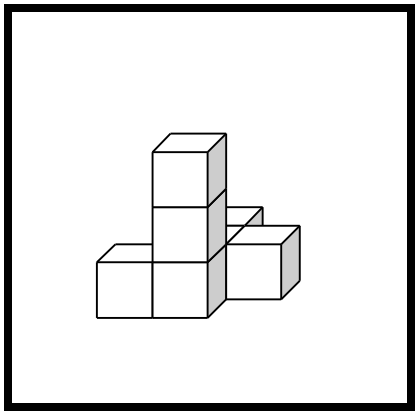

Here is one view of a building. Circle the figure that is another view of the same building.

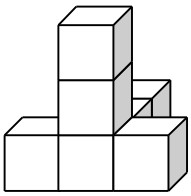

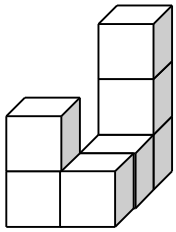

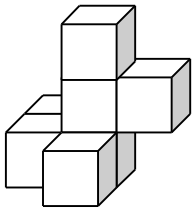

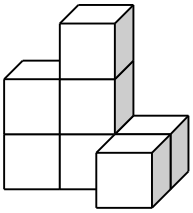

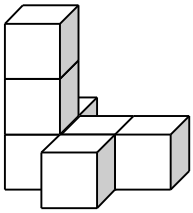

12.

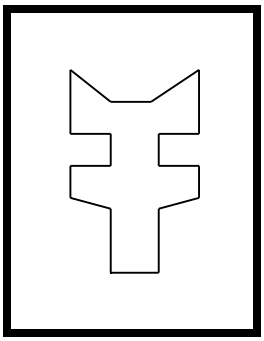

Look at the shape shown on the left. Circle a shape on the right that is congruent.

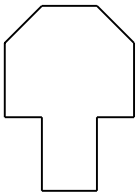

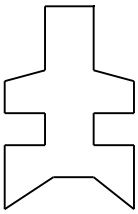

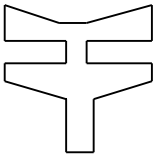

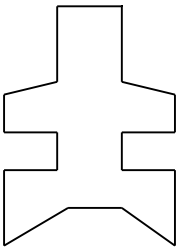

TEAMS Mathematics © 2002 by the Los Angeles County Office of Education

Shown below are nets or jackets that when folded on the lines form three-dimensional figures.

A

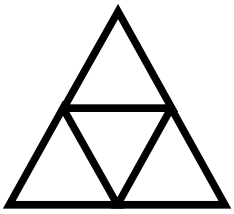

B

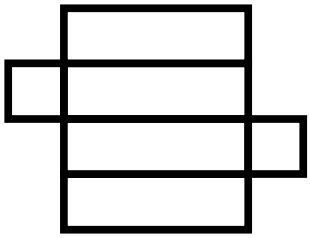

C

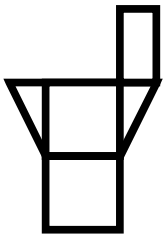

D

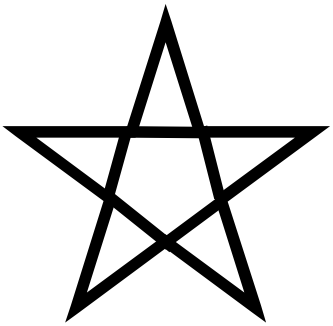

E

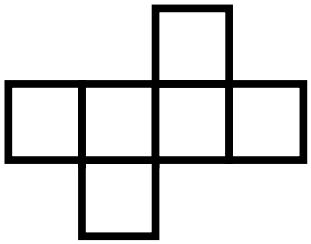

F

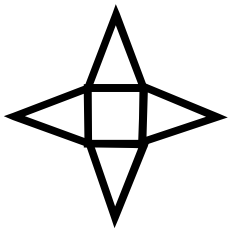

13. List the letters of all jackets pictured above that form pyramids.

_____

14. List the letters of all jackets pictured above that form prisms.

_____

TEAMS Mathematics © 2002 by the Los Angeles County Office of Education

15.

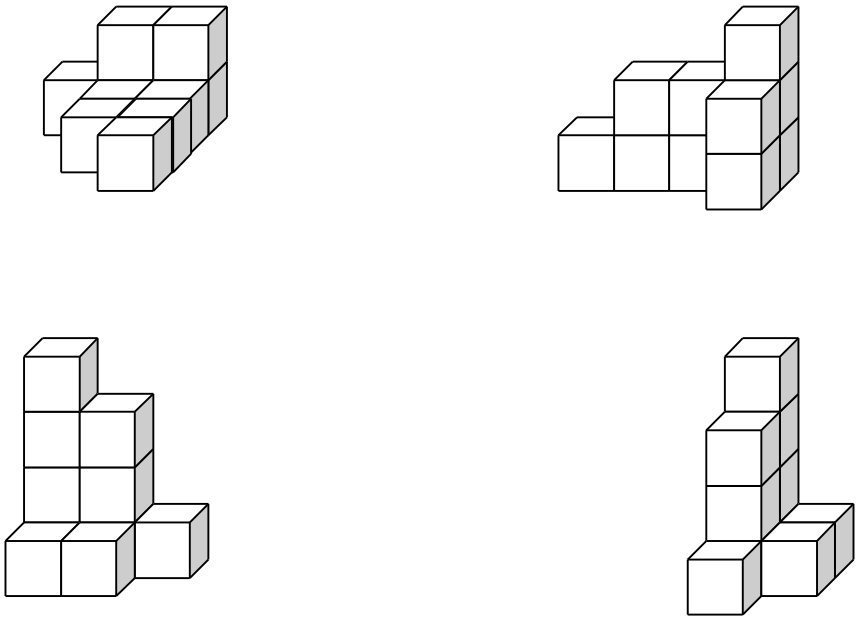

When shown from another perspective, a figure may appear to be different. Circle the figure below that is <u>not the same</u> as the others.

16.

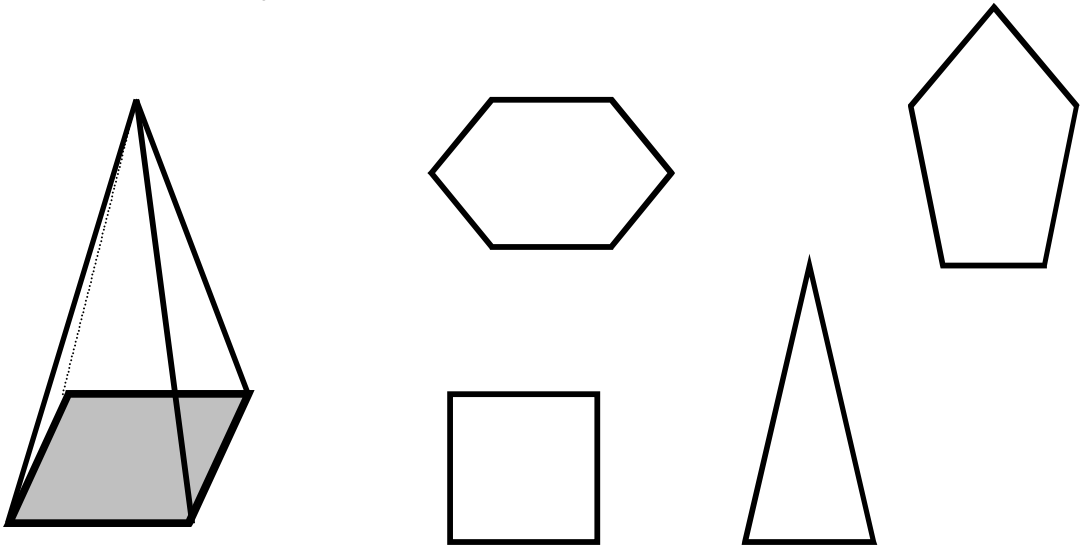

Circle all the types of polygons shown on the right that are needed to make the polyhedron shown on the left.

TEAMS Mathematics © 2002 by the Los Angeles County Office of Education

17.

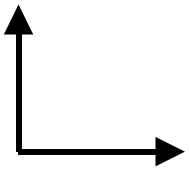

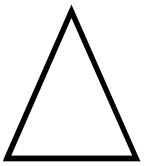

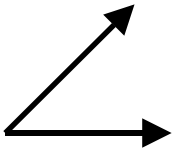

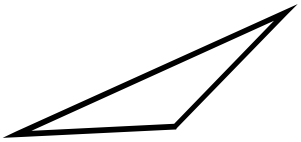

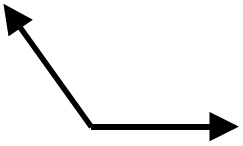

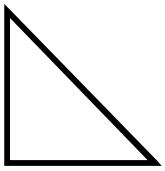

Record the letter of the diagrams shown on the left to the correct descriptions listed on the right.

A

Right Angle _____

B

Acute Angle_____

C

Obtuse Angle_____

D

Right Triangle_____

E

Acute Triangle_____

F

Obtuse Triangle_____

TEAMS Mathematics © 2002 by the Los Angeles County Office of Education

18a. Trace one Tangram piece that has at least one 90˚degree angle in the space provided below.

18b. Trace one Tangram piece that has <u>no</u> 90˚degree angles in the space provided below.

TEAMS Mathematics © 2002 by the Los Angeles County Office of Education

19. Build a rectangle using at least 2 non-congruent pieces from the 7 piece Tangram set. Trace the rectangle, then trace the individual Tangram pieces inside the rectangle.

TEAMS Mathematics © 2002 by the Los Angeles County Office of Education

20a.

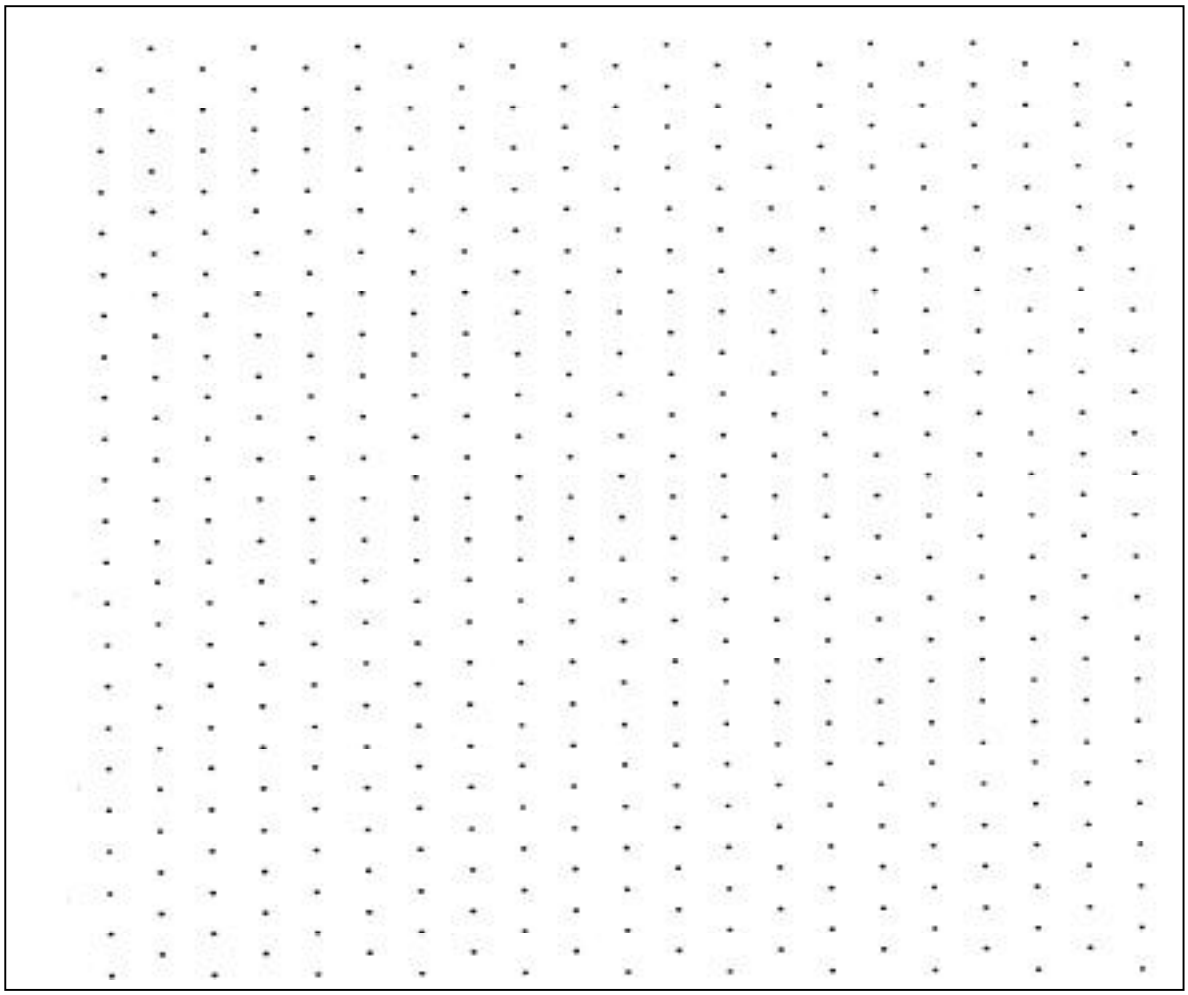

Think about the attributes of a prism. Now, draw a prism in the space provided below.

20b. List at least four attributes of your prism.

_____

_____

_____

_____

_____

TEAMS Mathematics © 2002 by the Los Angeles County Office of Education